Telling time to the quarter hour

1 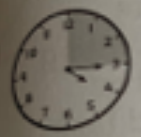 quarter past 4 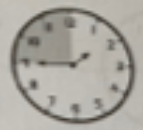 quarter to 2

Colour each quarter past or quarter to.

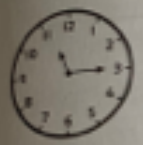 quarter past 11 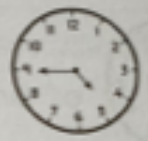 quarter to 5

2 Match each clock with the right time.

quarter past 2 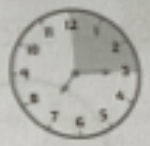

quarter to 11 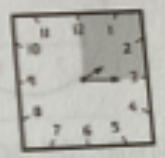

quarter past 7 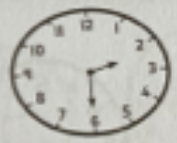

half past 2 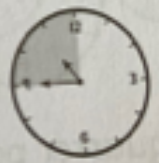

3 What time is it?

a) 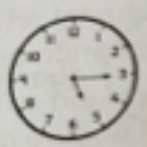

b) 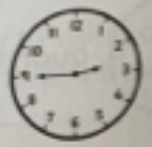

c) The minute hand is pointing to the 9. The hour hand has almost reached the 5.

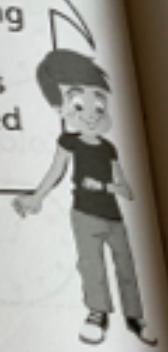

4 Draw each time on the clocks.

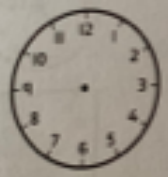

quarter past 6

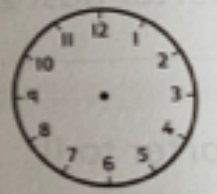

quarter to 10

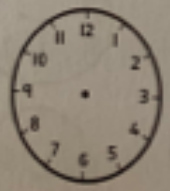

quarter past 8

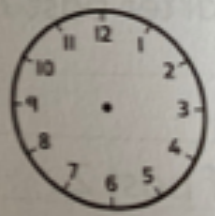

quarter to 4